Name: _____ Teacher: _____ School: _____

Grade 1: Lesson 1 Add within 10 using the strategy of making 10 with drawings (ten frames).

Use two different colors to model the story in the ten frame.

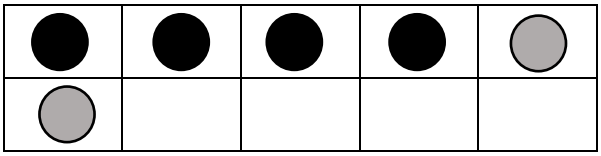

Example:

Jack caught 4 fish. His brother caught 2 fish.

How many fish did the brothers catch? _____

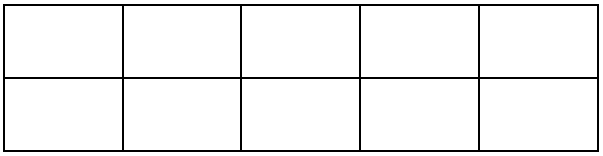

Sam found 2 dimes on the rug. Matthew found 6 dime on the chair.

How many dimes were found? _____

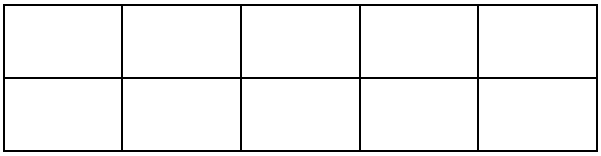

Three otters were playing in the aquarium display. Four more otters joined the fun.

How many otters were playing? _____

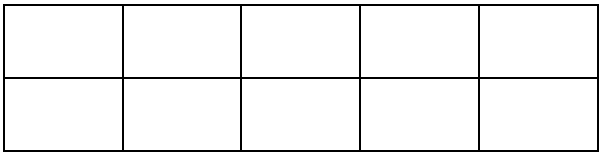

Your dog, Spot, has five squeaker toys in his bucket. Mom found 2 more under the couch.

How many toys does Spot have?

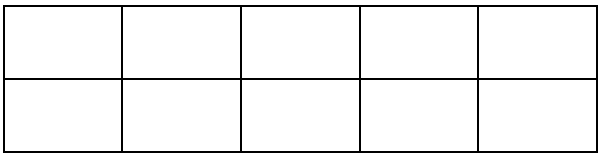

There is 1 duck swimming in the pond. Seven more ducks land beside her and start to swim.

How many ducks are swimming? _____

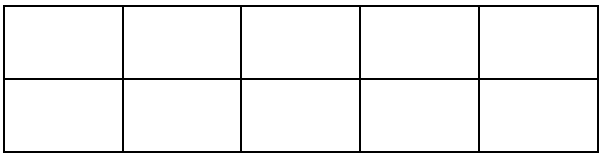

Seven cows were eating in the north field and 3 cows were grazing in the south field.

How many cows were eating grass? _____

Name: _____ Teacher: _____ School: _____

Grade 1: Lesson 2 Add within 10 using the strategy of making 10 with (ten frames).

TJ is trying to exercise more. She is riding her bike around the track at the park. Her goal is to go around 10 times without stopping. She has already made it around 9 times. How many more does she have to go?

Cacie helped her mom bake 3 batches of cookies for school. They need 10 batches of cookies altogether. How many more batches of cookies do Cacie and her mom need to bake?

Riley wants to hit 10 baseballs in a row without missing. He has already hit 8 in a row. How many more does he have to hit in a row?

Name: _____ Teacher: _____ School: _____

Grade 1: Lesson 3 Add within 20 using the strategy of making 10 with (ten frames).

Abby has 6 pink flowers and 9 yellow flowers. How many does she have altogether?

Jake has 7 pencils and his brother Reece has 4 pencils. They put their pencils in a box together. How many pencils do they have?

Thomas the cat has 9 toy mice. His owner found 7 mice under the sofa and gave them to Thomas. How many toy mice does Thomas have altogether?

Name: _____ Teacher: _____ School: _____

Grade 1: Lesson 4 Add within 10 using number bonds

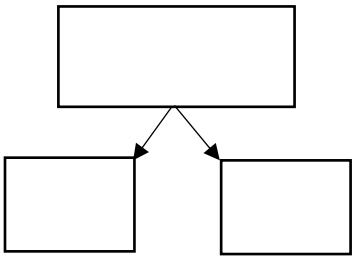

9 little bears went to play in the forest. 2 Bears wanted to play tag. The other bears wanted to play hide-n-seek. How may bears wanted to play hide-n-seek?

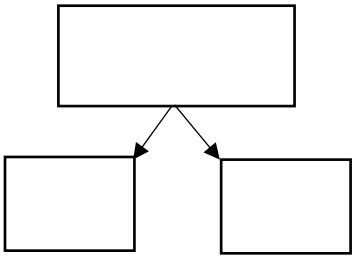

8 bears were fishing for dinner. 5 bears had been fishing all day. The rest of the bears came after lunch. How many bears came after lunch?

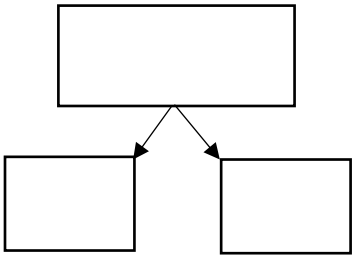

Rich bought 6 cans of soda on Monday. He bought some more on Tuesday. Now, he has 9 cans of soda. How many cans did Rich buy on Tuesday?

Name: _____ Teacher: _____ School: _____

Grade 1: Lesson 5 Add within 20 using number bonds

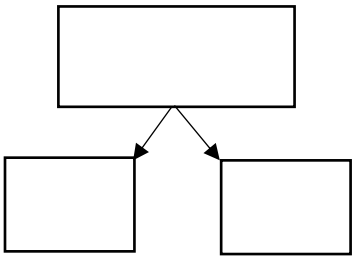

Scott has 13 cookies. His mom gives him some more. Now, he has 17 cookies. How many cookies did his mom give him?

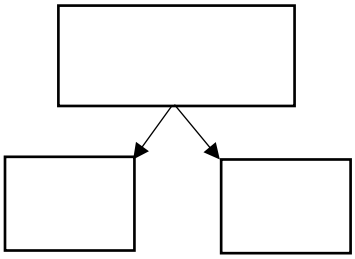

Maria had 6 crayons. Her brother gave her some more. She now has 11 crayons. How many crayons did her brother give her?

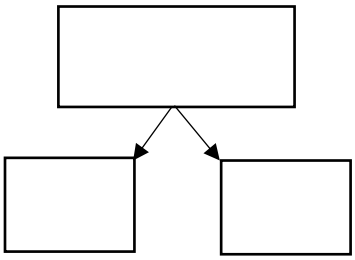

Kim and her mom were planting 16 flowers. They have already planted 7. How many more flowers do they need to plant?

Sourced from EngageNY/Eureka.